**Šifra 1**

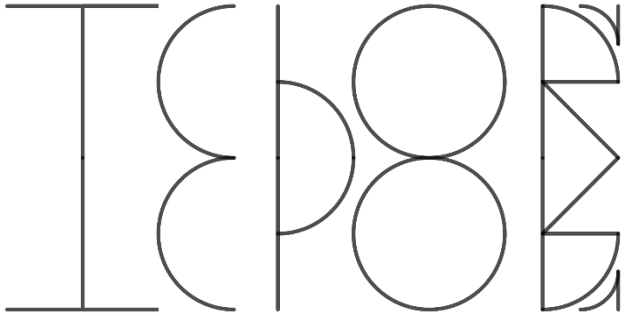

**Šifra 1**

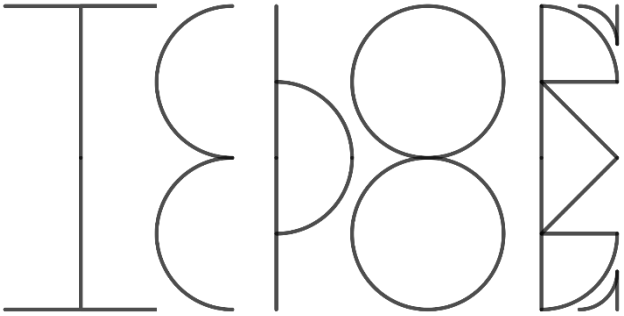

**Šifra 1**

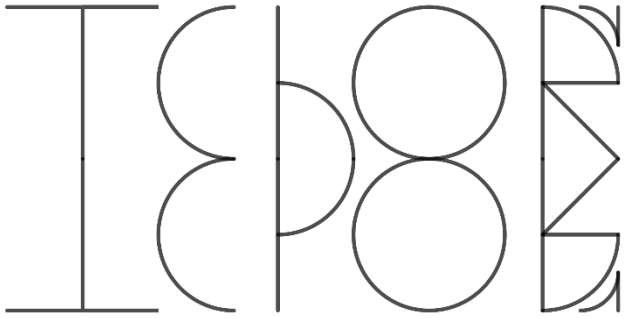

**Šifra 1**

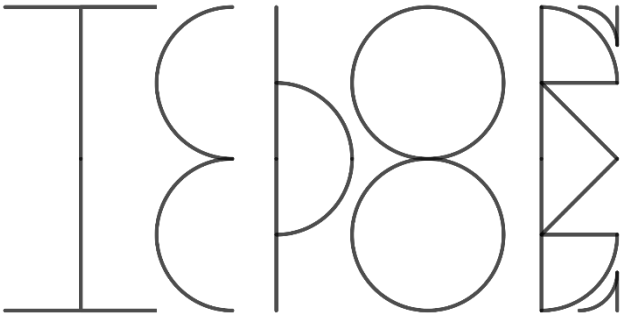

**Šifra 1**

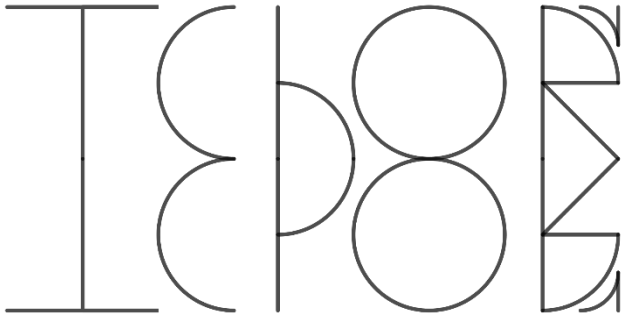

**Šifra 1**

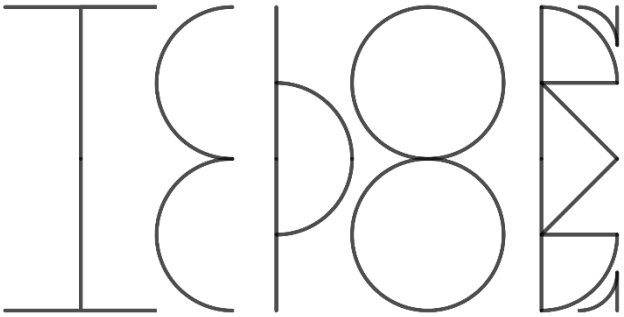

**Šifra 1**

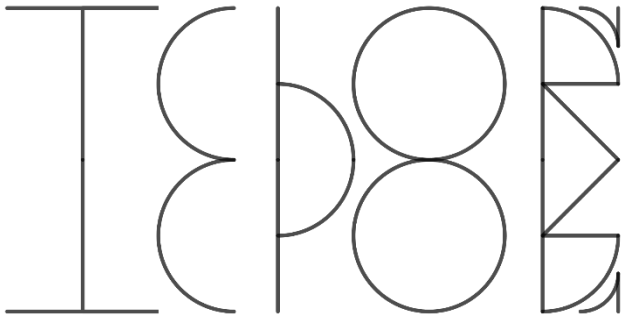

**Šifra 1**

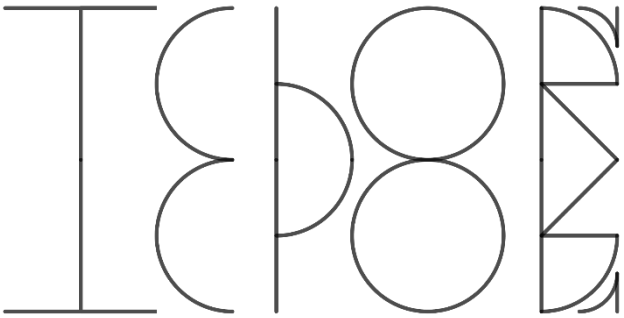

**Šifra 1**

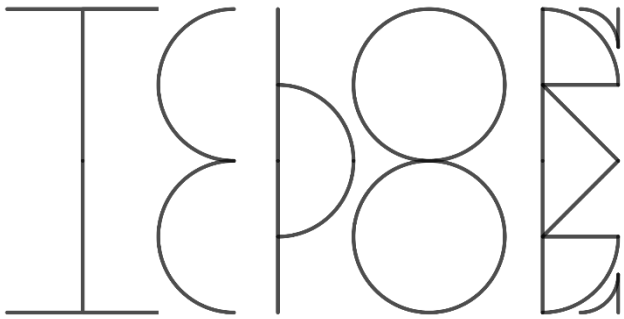

**Šifra 1**

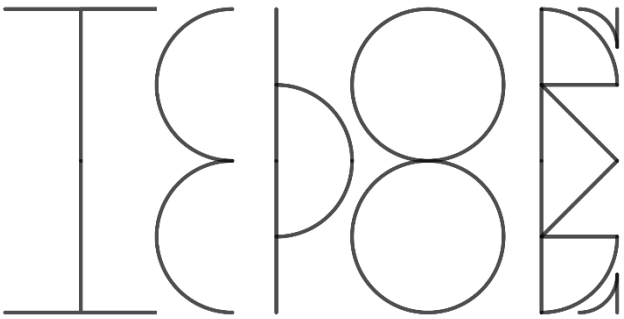

**Šifra 2**
→→↘↓↓↓↓←↑↑←←←←←↓↓←↑↑↑↗←↖↙↙↖→↗↗↗→↘↓→→

**Šifra 2**
→→↘↓↓↓↓←↑↑←←←←←↓↓←↑↑↑↗←↖↙↙↖→↗↗↗→↘↓→→

**Šifra 2**
→→↘↓↓↓↓←↑↑←←←←←↓↓←↑↑↑↗←↖↙↙↖→↗↗↗→↘↓→→

**Šifra 2**
→→↘↓↓↓↓←↑↑←←←←←↓↓←↑↑↑↗←↖↙↙↖→↗↗↗→↘↓→→

**Šifra 2**
→→↘↓↓↓↓←↑↑←←←←←↓↓←↑↑↑↗←↖↙↙↖→↗↗↗→↘↓→→

**Šifra 2**
→→↘↓↓↓↓←↑↑←←←←←↓↓←↑↑↑↗←↖↙↙↖→↗↗↗→↘↓→→

**Šifra 2**
→→↘↓↓↓↓←↑↑←←←←←↓↓←↑↑↑↗←↖↙↙↖→↗↗↗→↘↓→→

**Šifra 2**
→→↘↓↓↓↓←↑↑←←←←←↓↓←↑↑↑↗←↖↙↙↖→↗↗↗→↘↓→→

**Šifra 2**
→→↘↓↓↓↓←↑↑←←←←←↓↓←↑↑↑↗←↖↙↙↖→↗↗↗→↘↓→→

**Šifra 2**
→→↘↓↓↓↓←↑↑←←←←←↓↓←↑↑↑↗←↖↙↙↖→↗↗↗→↘↓→→

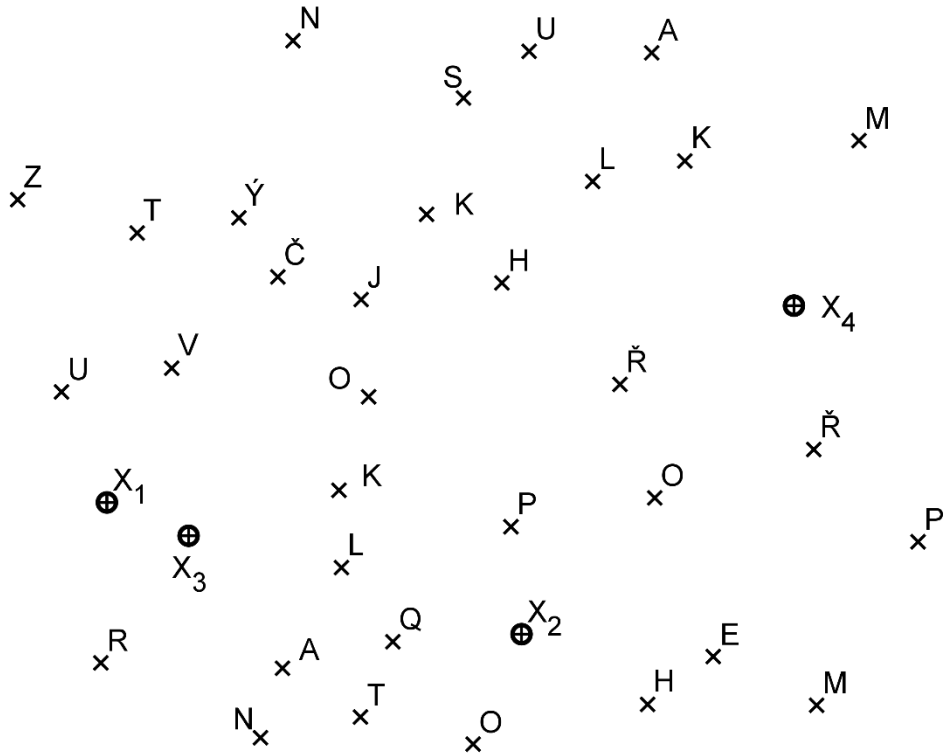

**Šifra 3**

Určete množinu všech bodů:

a) od kterých jsou body $X_1, X_2$ stejně vzdálené;

b) ze kterých je vidět úsečka $X_3X_4$ pod pravým úhlem.

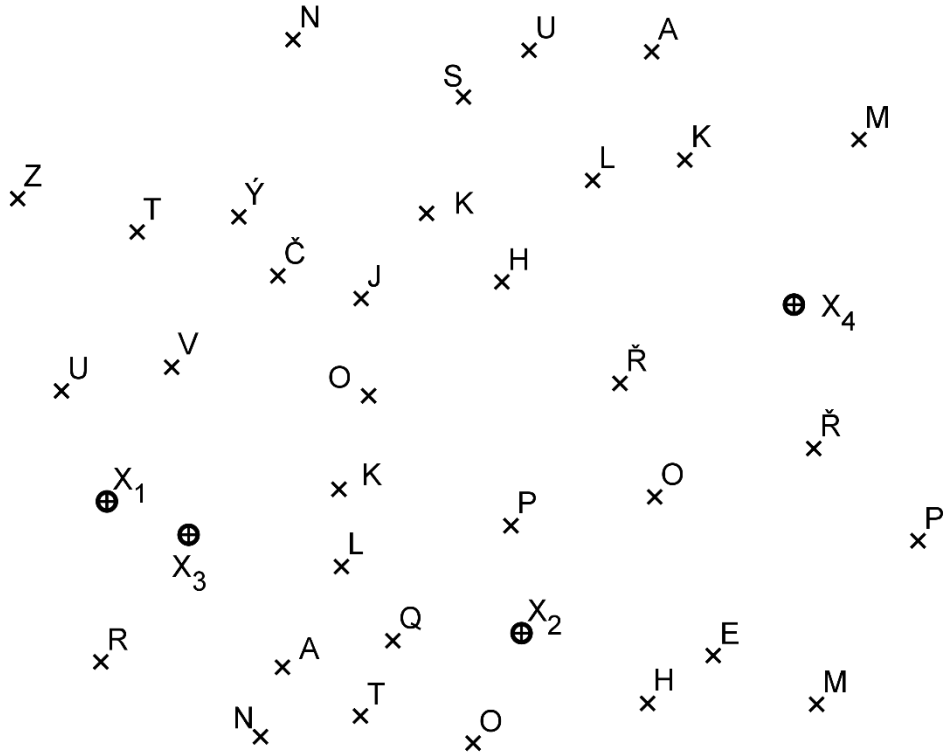

**Šifra 3**

Určete množinu všech bodů:

a) od kterých jsou body $X_1, X_2$ stejně vzdálené;

b) ze kterých je vidět úsečka $X_3X_4$ pod pravým úhlem.

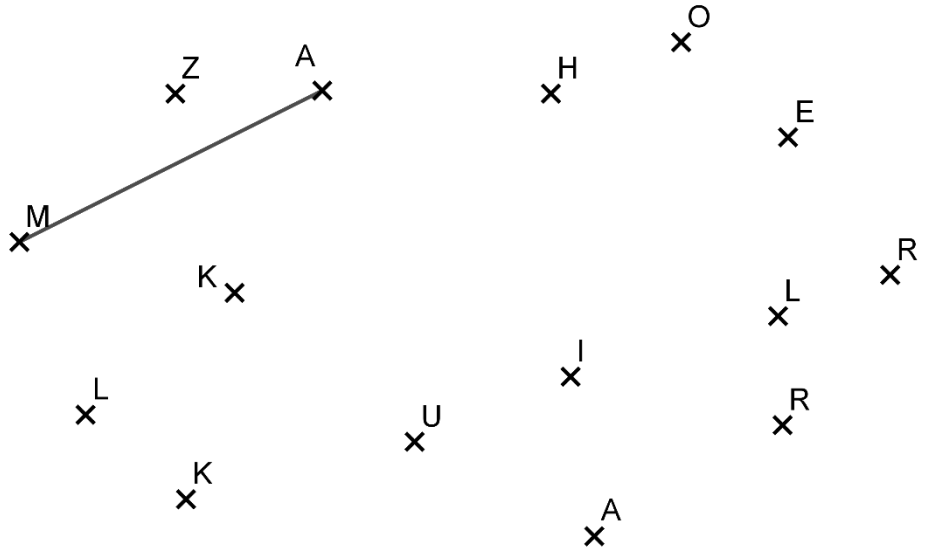

**Šifra 4**

$+40°;\ -65°;\ -55°;\ -105°;\ +325°$

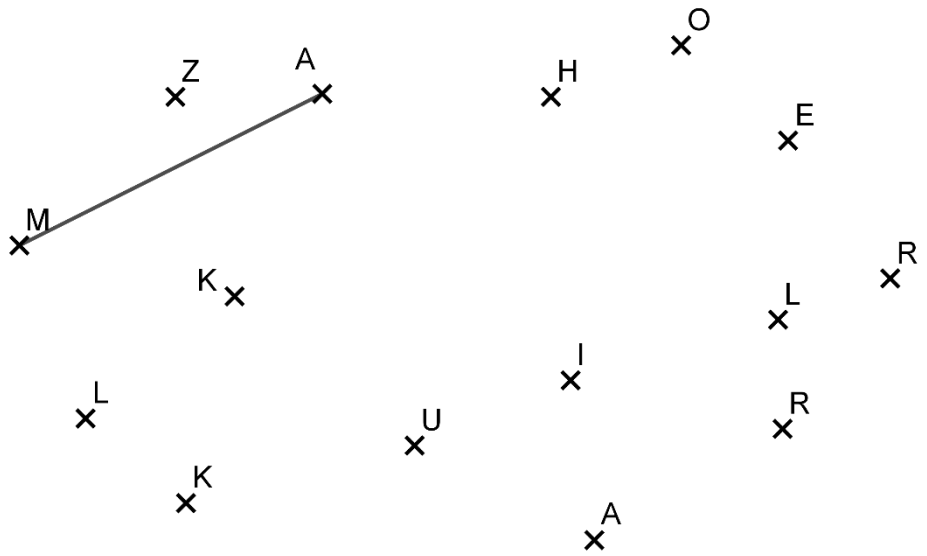

**Šifra 4**

$+40°;\ -65°;\ -55°;\ -105°;\ +325°$

**Šifra 5**

| | | | | | |
|---|---|---|---|---|---|
| 1; 6 | 6; 5 | 8; 8 | 3; 4 | 5; 3 | 8; 1 |
| 1; 8 | 5; 6 | 8; 7 | 2; 4 | 5; 1 | 8; 2 |
| 2; 7 | 6; 7 | 9; 6 | 1; 3 | 5; 2 | 9; 4 |
| 3; 8 | 7; 6 | 10; 6 | 2; 2 | 6; 2 | 10; 2 |
| 3; 6 | 6; 5 | 10; 8 | 3; 2 | 6; 3 | 8; 2 |
| | | | | 6; 1 | 10; 2 |
| | | | | | 10; 1 |

**Šifra 5**

| | | | | | |
|---|---|---|---|---|---|
| 1; 6 | 6; 5 | 8; 8 | 3; 4 | 5; 3 | 8; 1 |
| 1; 8 | 5; 6 | 8; 7 | 2; 4 | 5; 1 | 8; 2 |
| 2; 7 | 6; 7 | 9; 6 | 1; 3 | 5; 2 | 9; 4 |
| 3; 8 | 7; 6 | 10; 6 | 2; 2 | 6; 2 | 10; 2 |
| 3; 6 | 6; 5 | 10; 8 | 3; 2 | 6; 3 | 8; 2 |
| | | | | 6; 1 | 10; 2 |
| | | | | | 10; 1 |

**Šifra 5**

| | | | | | |
|---|---|---|---|---|---|
| 1; 6 | 6; 5 | 8; 8 | 3; 4 | 5; 3 | 8; 1 |
| 1; 8 | 5; 6 | 8; 7 | 2; 4 | 5; 1 | 8; 2 |
| 2; 7 | 6; 7 | 9; 6 | 1; 3 | 5; 2 | 9; 4 |
| 3; 8 | 7; 6 | 10; 6 | 2; 2 | 6; 2 | 10; 2 |
| 3; 6 | 6; 5 | 10; 8 | 3; 2 | 6; 3 | 8; 2 |
| | | | | 6; 1 | 10; 2 |
| | | | | | 10; 1 |

**Šifra 5**

| | | | | | |
|---|---|---|---|---|---|
| 1; 6 | 6; 5 | 8; 8 | 3; 4 | 5; 3 | 8; 1 |
| 1; 8 | 5; 6 | 8; 7 | 2; 4 | 5; 1 | 8; 2 |
| 2; 7 | 6; 7 | 9; 6 | 1; 3 | 5; 2 | 9; 4 |
| 3; 8 | 7; 6 | 10; 6 | 2; 2 | 6; 2 | 10; 2 |
| 3; 6 | 6; 5 | 10; 8 | 3; 2 | 6; 3 | 8; 2 |
| | | | | 6; 1 | 10; 2 |
| | | | | | 10; 1 |

**Šifra 5**

| | | | | | |
|---|---|---|---|---|---|
| 1; 6 | 6; 5 | 8; 8 | 3; 4 | 5; 3 | 8; 1 |
| 1; 8 | 5; 6 | 8; 7 | 2; 4 | 5; 1 | 8; 2 |
| 2; 7 | 6; 7 | 9; 6 | 1; 3 | 5; 2 | 9; 4 |
| 3; 8 | 7; 6 | 10; 6 | 2; 2 | 6; 2 | 10; 2 |
| 3; 6 | 6; 5 | 10; 8 | 3; 2 | 6; 3 | 8; 2 |
| | | | | 6; 1 | 10; 2 |
| | | | | | 10; 1 |

**Šifra 6**

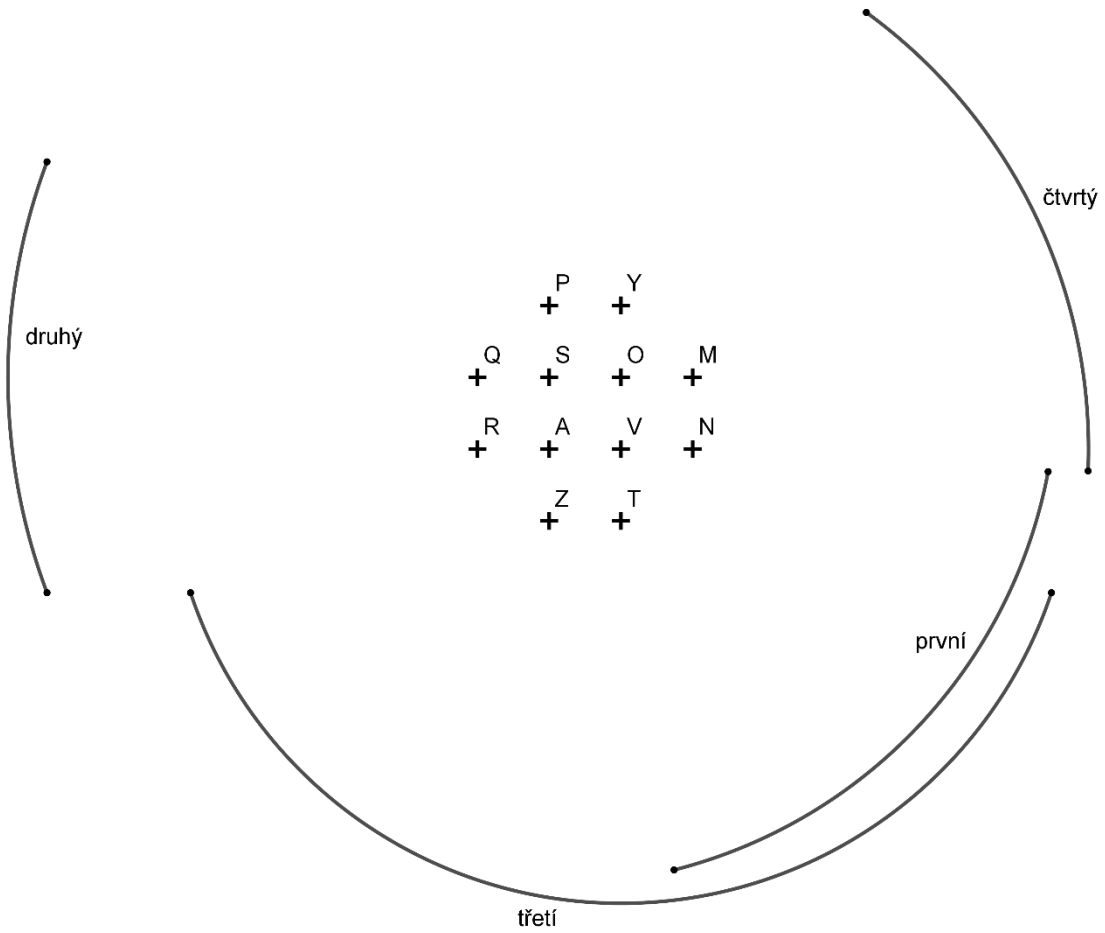


**Šifra 6**

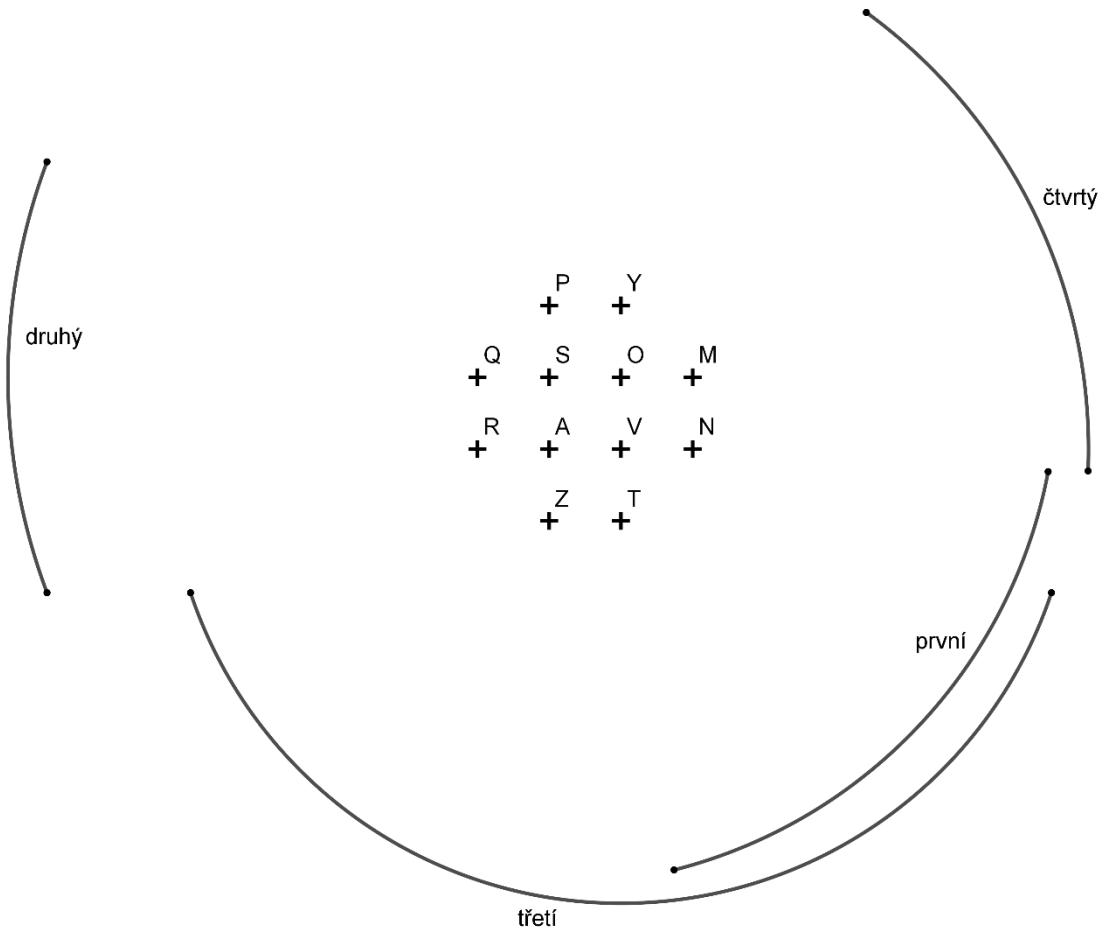

**Šifra 7**

$3; 5; \overrightarrow{0; -4}$
$2; -1; \overrightarrow{-1; 0}$
$7; 1; \overrightarrow{0; 4}$
$3; -3; \overrightarrow{-2; 0}$
$9; 5; \overrightarrow{0; -4}$
$5; -3; \overrightarrow{0; 4}$
$7; -3; \overrightarrow{-2; 0}$
$1; -3; \overrightarrow{0; 8}$
$6; -1; \overrightarrow{-1; 0}$
$9; 1; \overrightarrow{-2; 4}$
$-1; 1; \overrightarrow{8; 0}$

**Šifra 7**

$3; 5; \overrightarrow{0; -4}$
$2; -1; \overrightarrow{-1; 0}$
$7; 1; \overrightarrow{0; 4}$
$3; -3; \overrightarrow{-2; 0}$
$9; 5; \overrightarrow{0; -4}$
$5; -3; \overrightarrow{0; 4}$
$7; -3; \overrightarrow{-2; 0}$
$1; -3; \overrightarrow{0; 8}$
$6; -1; \overrightarrow{-1; 0}$
$9; 1; \overrightarrow{-2; 4}$
$-1; 1; \overrightarrow{8; 0}$

**Šifra 7**

$3; 5; \overrightarrow{0; -4}$
$2; -1; \overrightarrow{-1; 0}$
$7; 1; \overrightarrow{0; 4}$
$3; -3; \overrightarrow{-2; 0}$
$9; 5; \overrightarrow{0; -4}$
$5; -3; \overrightarrow{0; 4}$
$7; -3; \overrightarrow{-2; 0}$
$1; -3; \overrightarrow{0; 8}$
$6; -1; \overrightarrow{-1; 0}$
$9; 1; \overrightarrow{-2; 4}$
$-1; 1; \overrightarrow{8; 0}$

**Šifra 7**

$3; 5; \overrightarrow{0; -4}$
$2; -1; \overrightarrow{-1; 0}$
$7; 1; \overrightarrow{0; 4}$
$3; -3; \overrightarrow{-2; 0}$
$9; 5; \overrightarrow{0; -4}$
$5; -3; \overrightarrow{0; 4}$
$7; -3; \overrightarrow{-2; 0}$
$1; -3; \overrightarrow{0; 8}$
$6; -1; \overrightarrow{-1; 0}$
$9; 1; \overrightarrow{-2; 4}$
$-1; 1; \overrightarrow{8; 0}$

**Šifra 7**

$3; 5; \overrightarrow{0; -4}$
$2; -1; \overrightarrow{-1; 0}$
$7; 1; \overrightarrow{0; 4}$
$3; -3; \overrightarrow{-2; 0}$
$9; 5; \overrightarrow{0; -4}$
$5; -3; \overrightarrow{0; 4}$
$7; -3; \overrightarrow{-2; 0}$
$1; -3; \overrightarrow{0; 8}$
$6; -1; \overrightarrow{-1; 0}$
$9; 1; \overrightarrow{-2; 4}$
$-1; 1; \overrightarrow{8; 0}$

**Šifra 7**

$3; 5; \overrightarrow{0; -4}$
$2; -1; \overrightarrow{-1; 0}$
$7; 1; \overrightarrow{0; 4}$
$3; -3; \overrightarrow{-2; 0}$
$9; 5; \overrightarrow{0; -4}$
$5; -3; \overrightarrow{0; 4}$
$7; -3; \overrightarrow{-2; 0}$
$1; -3; \overrightarrow{0; 8}$
$6; -1; \overrightarrow{-1; 0}$
$9; 1; \overrightarrow{-2; 4}$
$-1; 1; \overrightarrow{8; 0}$

**Šifra 7**

$3; 5; \overrightarrow{0; -4}$
$2; -1; \overrightarrow{-1; 0}$
$7; 1; \overrightarrow{0; 4}$
$3; -3; \overrightarrow{-2; 0}$
$9; 5; \overrightarrow{0; -4}$
$5; -3; \overrightarrow{0; 4}$
$7; -3; \overrightarrow{-2; 0}$
$1; -3; \overrightarrow{0; 8}$
$6; -1; \overrightarrow{-1; 0}$
$9; 1; \overrightarrow{-2; 4}$
$-1; 1; \overrightarrow{8; 0}$

**Šifra 7**

$3; 5; \overrightarrow{0; -4}$
$2; -1; \overrightarrow{-1; 0}$
$7; 1; \overrightarrow{0; 4}$
$3; -3; \overrightarrow{-2; 0}$
$9; 5; \overrightarrow{0; -4}$
$5; -3; \overrightarrow{0; 4}$
$7; -3; \overrightarrow{-2; 0}$
$1; -3; \overrightarrow{0; 8}$
$6; -1; \overrightarrow{-1; 0}$
$9; 1; \overrightarrow{-2; 4}$
$-1; 1; \overrightarrow{8; 0}$

**Šifra 7**

$3; 5; \overrightarrow{0; -4}$
$2; -1; \overrightarrow{-1; 0}$
$7; 1; \overrightarrow{0; 4}$
$3; -3; \overrightarrow{-2; 0}$
$9; 5; \overrightarrow{0; -4}$
$5; -3; \overrightarrow{0; 4}$
$7; -3; \overrightarrow{-2; 0}$
$1; -3; \overrightarrow{0; 8}$
$6; -1; \overrightarrow{-1; 0}$
$9; 1; \overrightarrow{-2; 4}$
$-1; 1; \overrightarrow{8; 0}$

**Šifra 7**

$3; 5; \overrightarrow{0; -4}$
$2; -1; \overrightarrow{-1; 0}$
$7; 1; \overrightarrow{0; 4}$
$3; -3; \overrightarrow{-2; 0}$
$9; 5; \overrightarrow{0; -4}$
$5; -3; \overrightarrow{0; 4}$
$7; -3; \overrightarrow{-2; 0}$
$1; -3; \overrightarrow{0; 8}$
$6; -1; \overrightarrow{-1; 0}$
$9; 1; \overrightarrow{-2; 4}$
$-1; 1; \overrightarrow{8; 0}$

**Šifra 7**

$3; 5; \overrightarrow{0; -4}$
$2; -1; \overrightarrow{-1; 0}$
$7; 1; \overrightarrow{0; 4}$
$3; -3; \overrightarrow{-2; 0}$
$9; 5; \overrightarrow{0; -4}$
$5; -3; \overrightarrow{0; 4}$
$7; -3; \overrightarrow{-2; 0}$
$1; -3; \overrightarrow{0; 8}$
$6; -1; \overrightarrow{-1; 0}$
$9; 1; \overrightarrow{-2; 4}$
$-1; 1; \overrightarrow{8; 0}$

**Šifra 7**

$3; 5; \overrightarrow{0; -4}$
$2; -1; \overrightarrow{-1; 0}$
$7; 1; \overrightarrow{0; 4}$
$3; -3; \overrightarrow{-2; 0}$
$9; 5; \overrightarrow{0; -4}$
$5; -3; \overrightarrow{0; 4}$
$7; -3; \overrightarrow{-2; 0}$
$1; -3; \overrightarrow{0; 8}$
$6; -1; \overrightarrow{-1; 0}$
$9; 1; \overrightarrow{-2; 4}$
$-1; 1; \overrightarrow{8; 0}$

**Šifra 7**

$3; 5; \overrightarrow{0; -4}$
$2; -1; \overrightarrow{-1; 0}$
$7; 1; \overrightarrow{0; 4}$
$3; -3; \overrightarrow{-2; 0}$
$9; 5; \overrightarrow{0; -4}$
$5; -3; \overrightarrow{0; 4}$
$7; -3; \overrightarrow{-2; 0}$
$1; -3; \overrightarrow{0; 8}$
$6; -1; \overrightarrow{-1; 0}$
$9; 1; \overrightarrow{-2; 4}$
$-1; 1; \overrightarrow{8; 0}$

**Šifra 7**

$3; 5; \overrightarrow{0; -4}$
$2; -1; \overrightarrow{-1; 0}$
$7; 1; \overrightarrow{0; 4}$
$3; -3; \overrightarrow{-2; 0}$
$9; 5; \overrightarrow{0; -4}$
$5; -3; \overrightarrow{0; 4}$
$7; -3; \overrightarrow{-2; 0}$
$1; -3; \overrightarrow{0; 8}$
$6; -1; \overrightarrow{-1; 0}$
$9; 1; \overrightarrow{-2; 4}$
$-1; 1; \overrightarrow{8; 0}$

**Šifra 7**

$3; 5; \overrightarrow{0; -4}$
$2; -1; \overrightarrow{-1; 0}$
$7; 1; \overrightarrow{0; 4}$
$3; -3; \overrightarrow{-2; 0}$
$9; 5; \overrightarrow{0; -4}$
$5; -3; \overrightarrow{0; 4}$
$7; -3; \overrightarrow{-2; 0}$
$1; -3; \overrightarrow{0; 8}$
$6; -1; \overrightarrow{-1; 0}$
$9; 1; \overrightarrow{-2; 4}$
$-1; 1; \overrightarrow{8; 0}$

**Šifra 7**

$3; 5; \overrightarrow{0; -4}$
$2; -1; \overrightarrow{-1; 0}$
$7; 1; \overrightarrow{0; 4}$
$3; -3; \overrightarrow{-2; 0}$
$9; 5; \overrightarrow{0; -4}$
$5; -3; \overrightarrow{0; 4}$
$7; -3; \overrightarrow{-2; 0}$
$1; -3; \overrightarrow{0; 8}$
$6; -1; \overrightarrow{-1; 0}$
$9; 1; \overrightarrow{-2; 4}$
$-1; 1; \overrightarrow{8; 0}$

**Šifra 8**

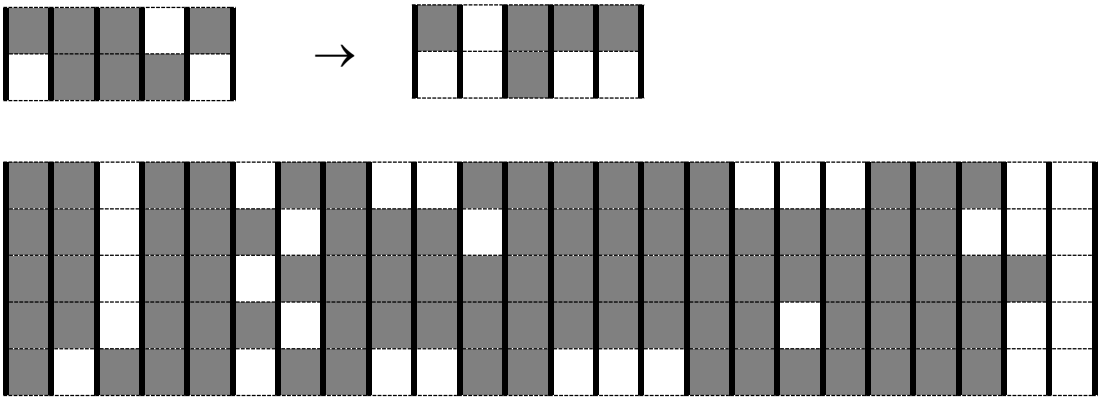

**Šifra 8**

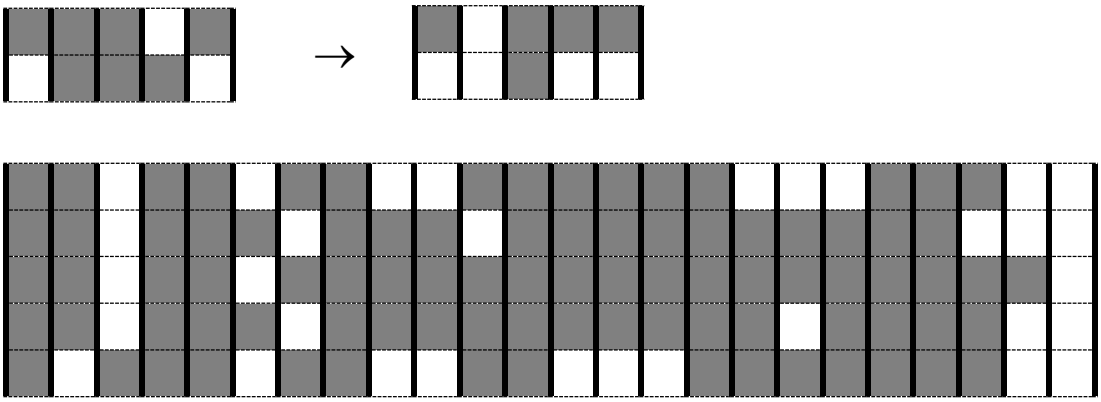

**Šifra 8**

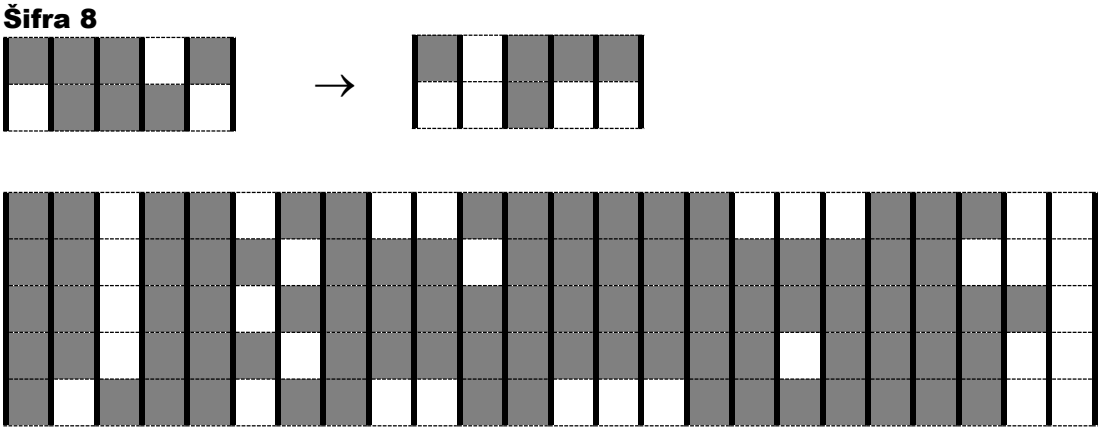

**Šifra 8**

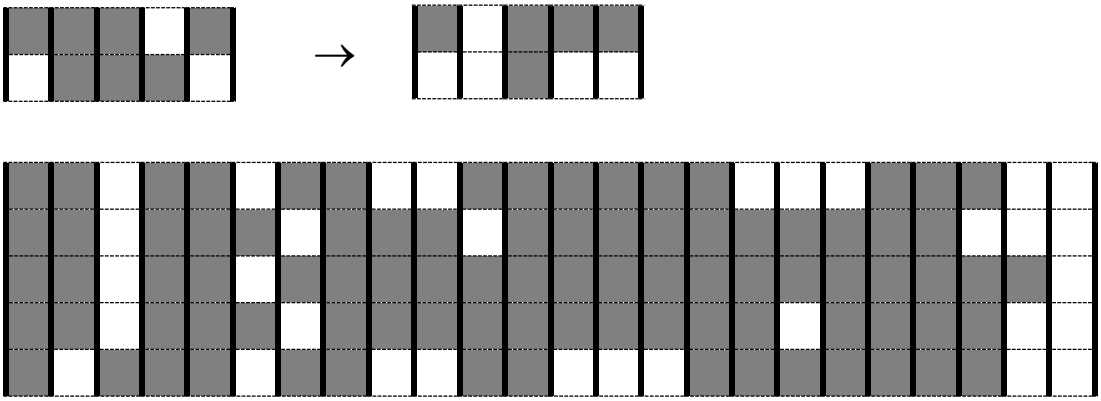

**Šifra 9**

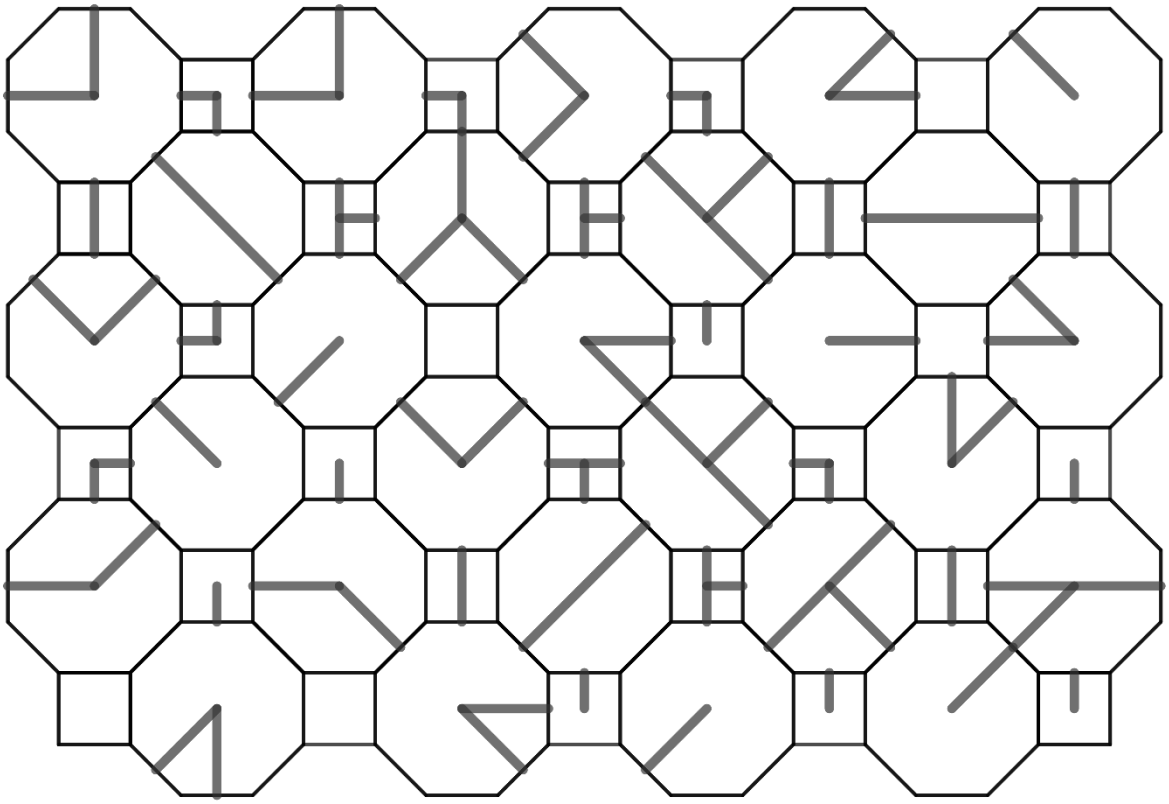

*Podle Pelánka: Hlavolamikon, str. 140*

**Šifra 9**

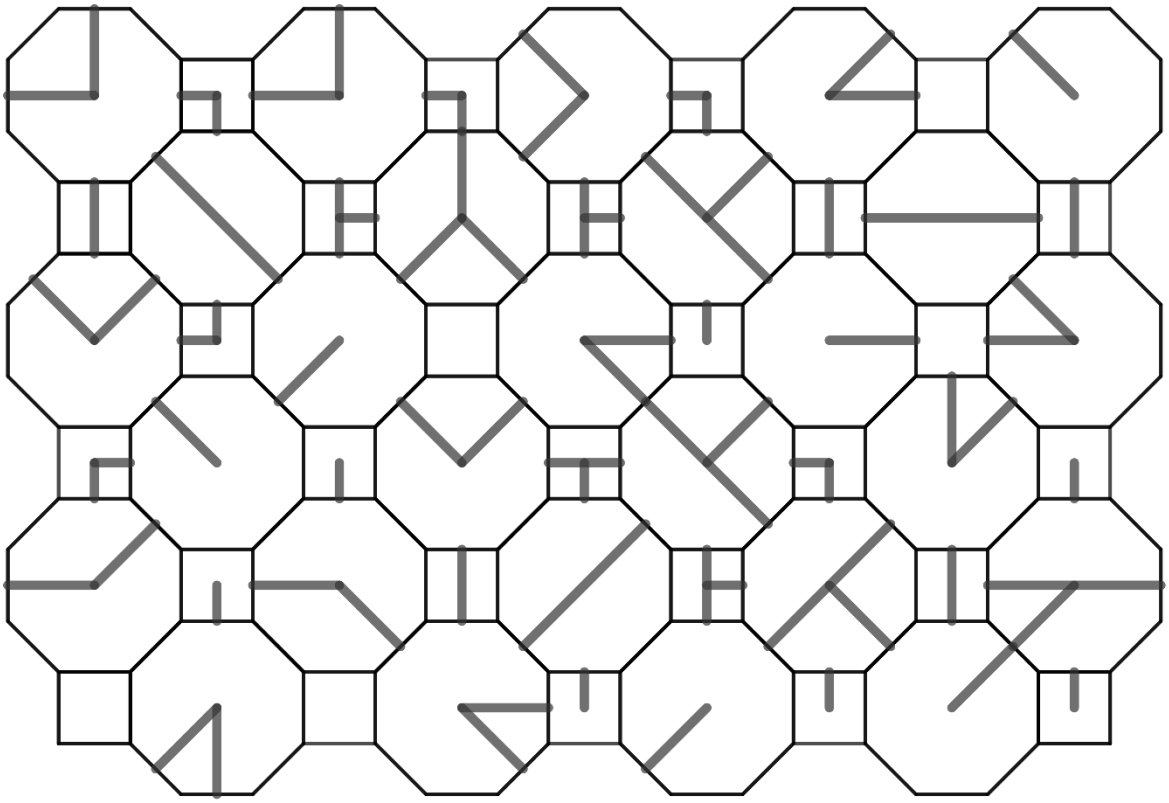

*Podle Pelánka: Hlavolamikon, str. 140*

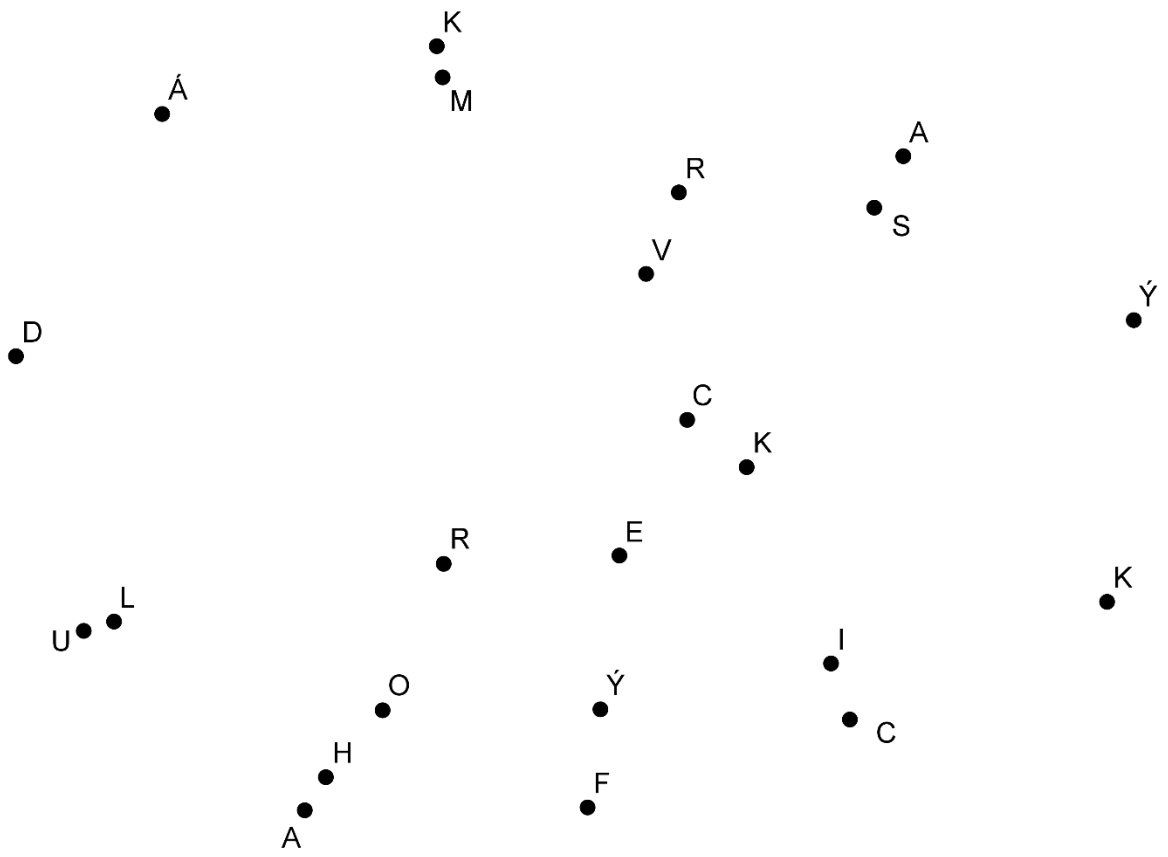

**Šifra 10**

Až je najdete, čtěte od nejmenšího proti směru hodinových ručiček

*Podle šifry 1 z Bedny 2003*

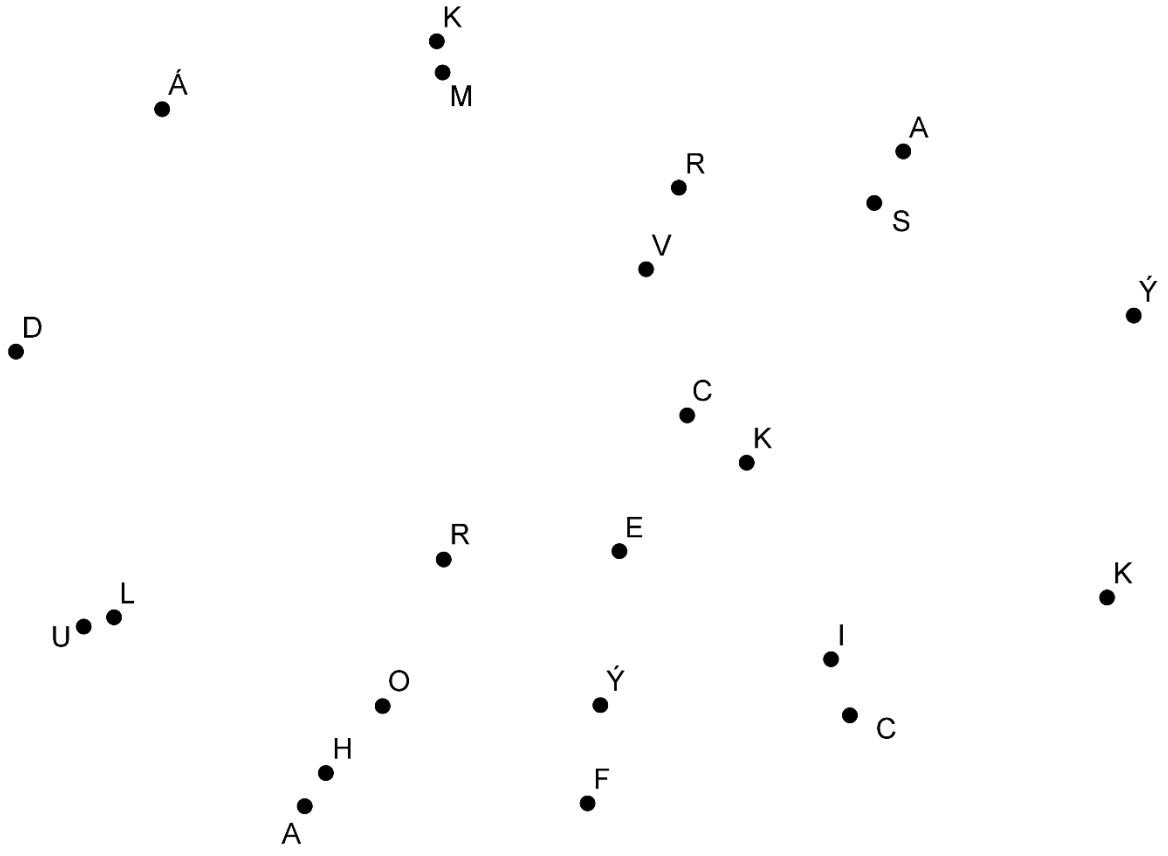

**Šifra 10**

Až je najdete, čtěte od nejmenšího proti směru hodinových ručiček

*Podle šifry 1 z Bedny 2003*

**Šifra 11**

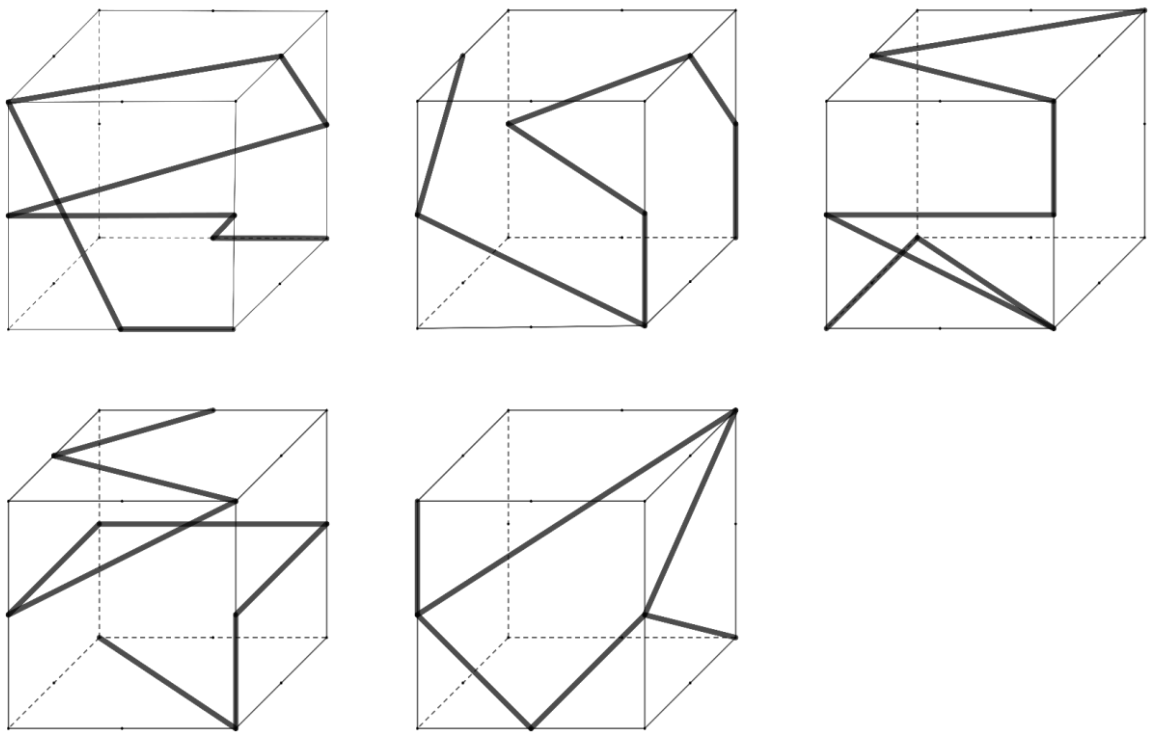

*Podle Cehákové závěrečné práce*

**Šifra 11**

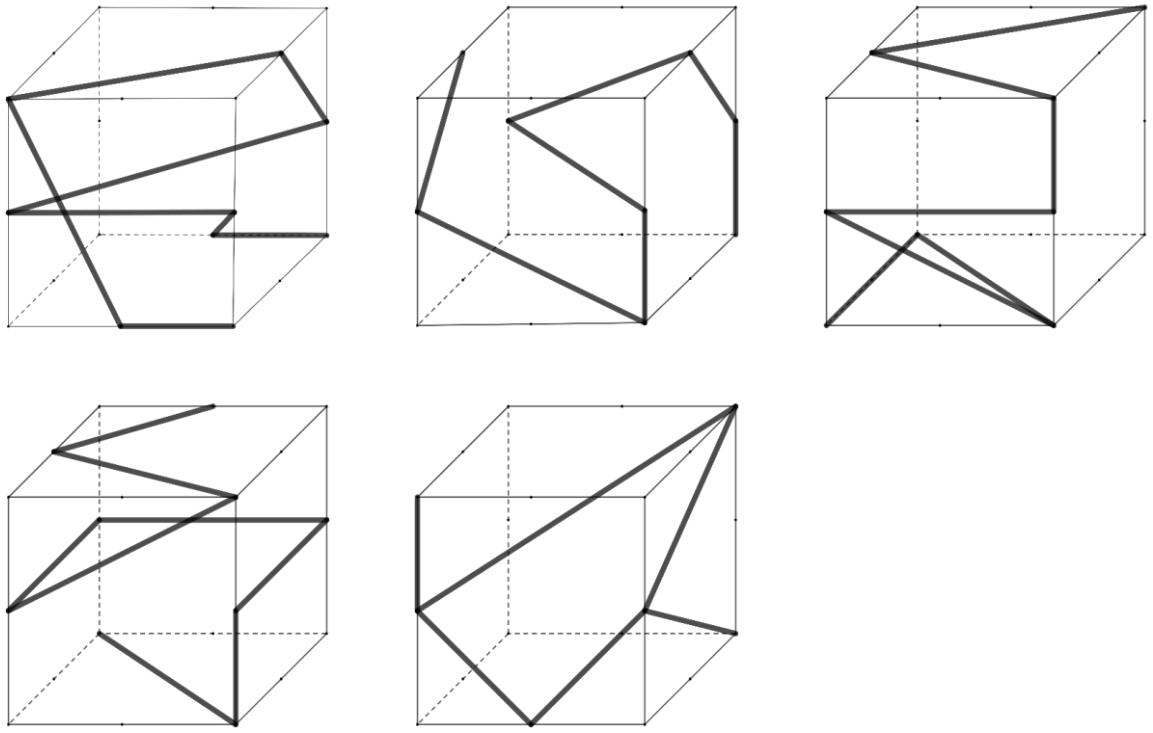

*Podle Cehákové závěrečné práce*

**Šifra 12**

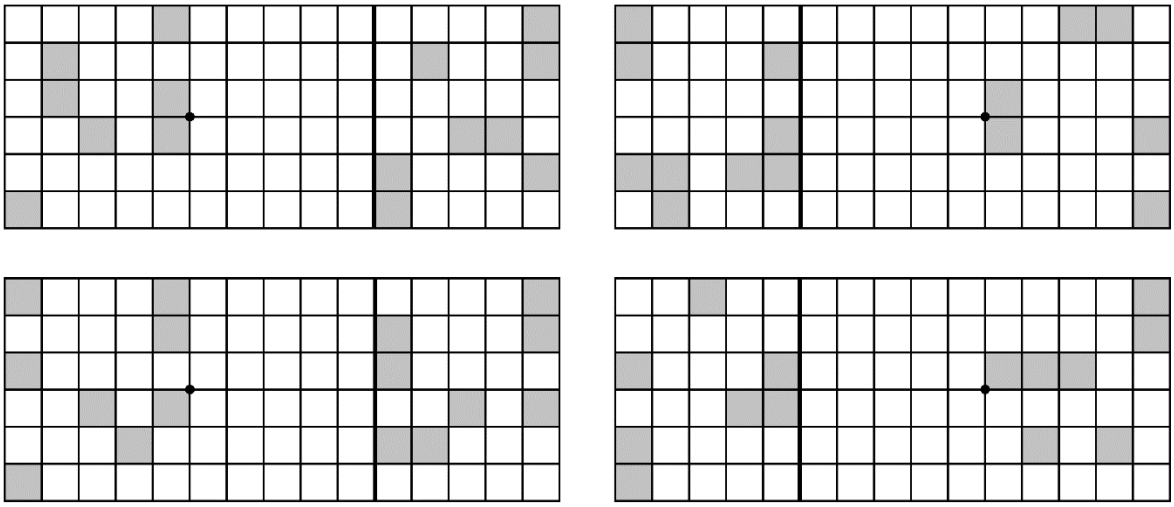

**Šifra 12**

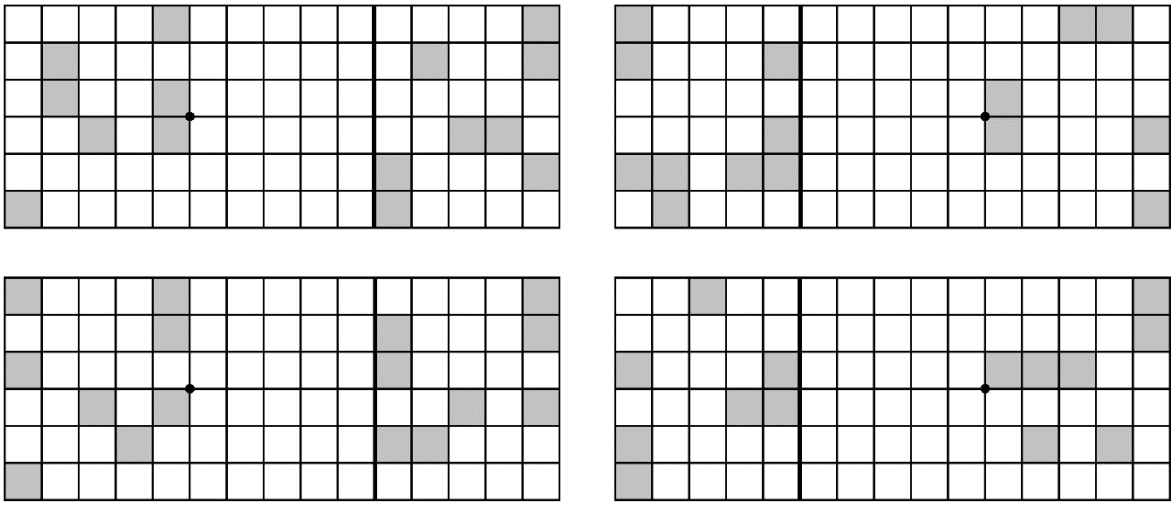

**Šifra 12**

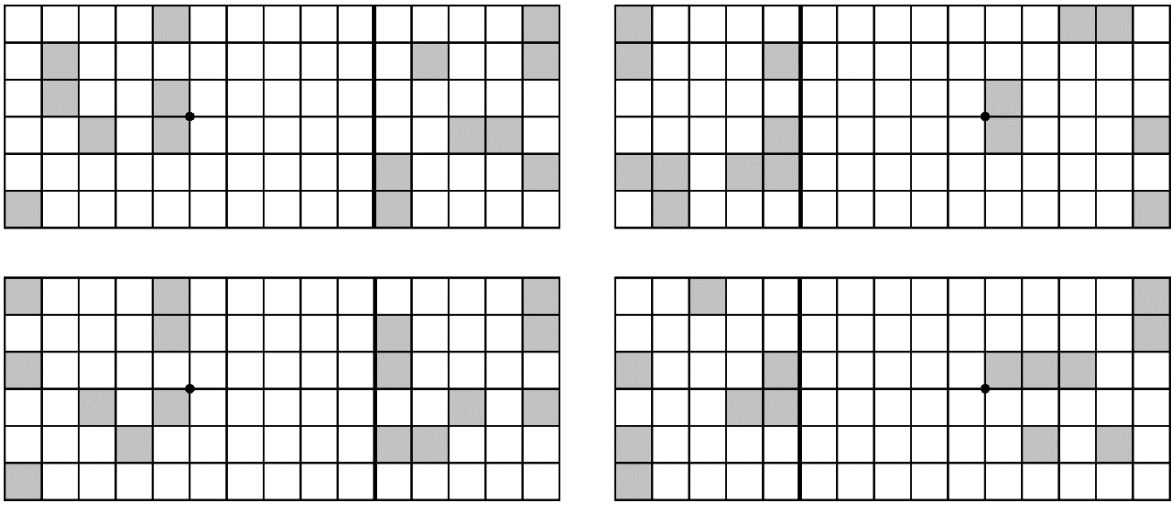

**Šifra 13**

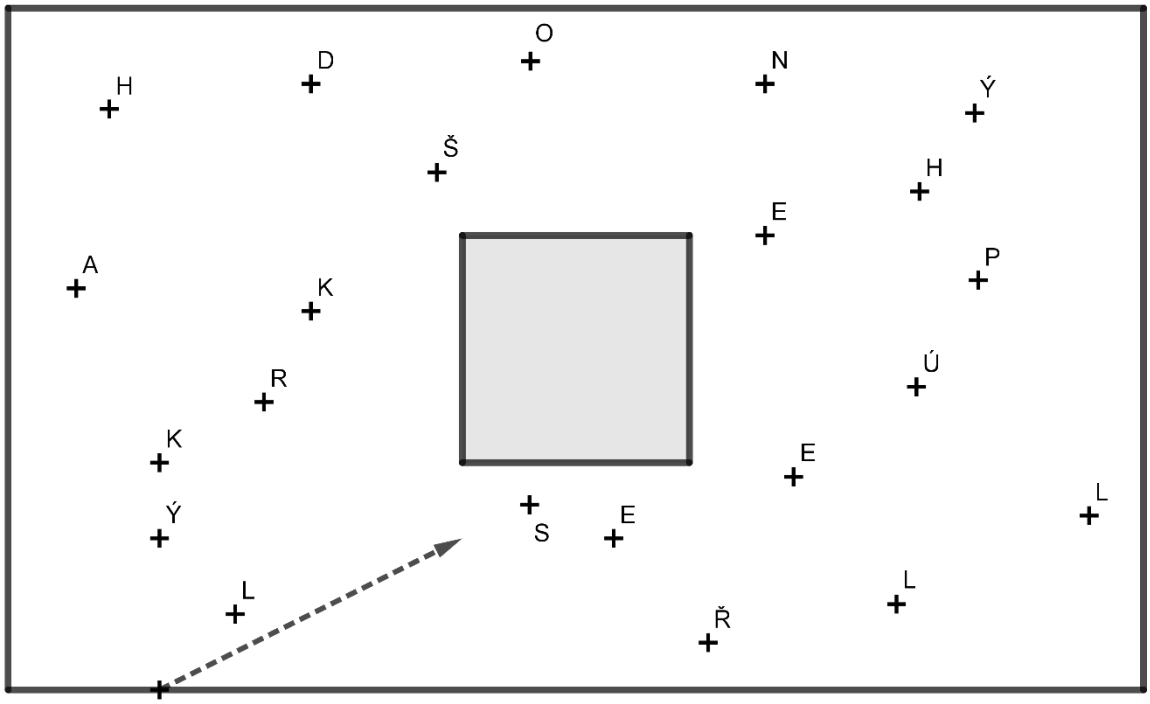


**Šifra 13**

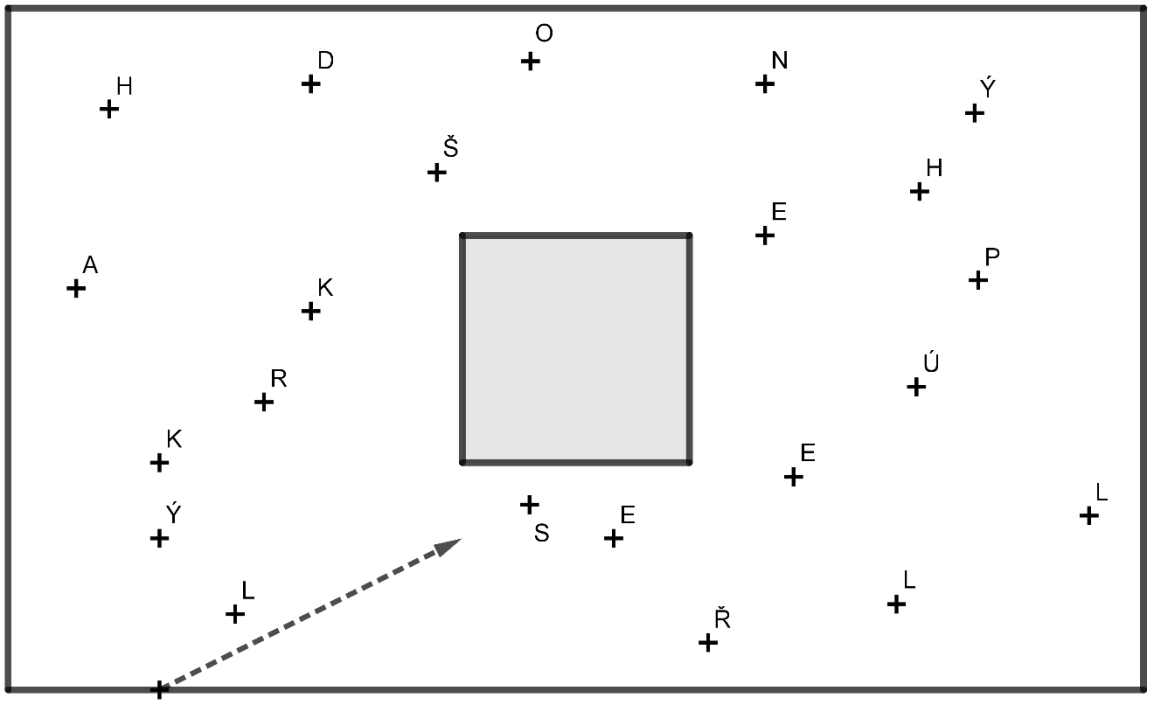

**Šifra 14**

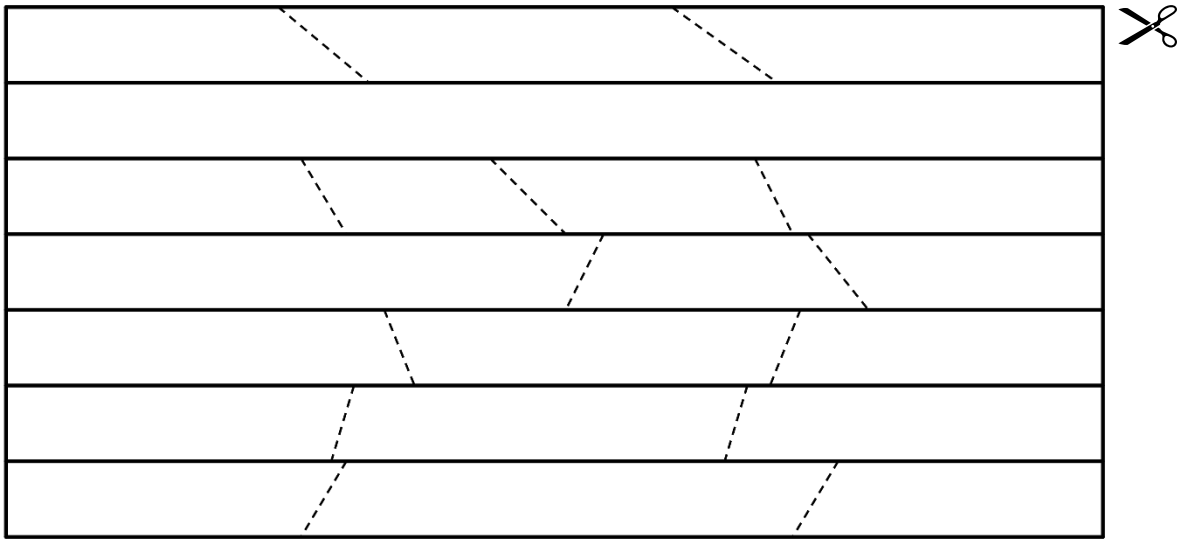

*Podle Pelánka: Hlavolamikon, str. 142*

**Šifra 14**

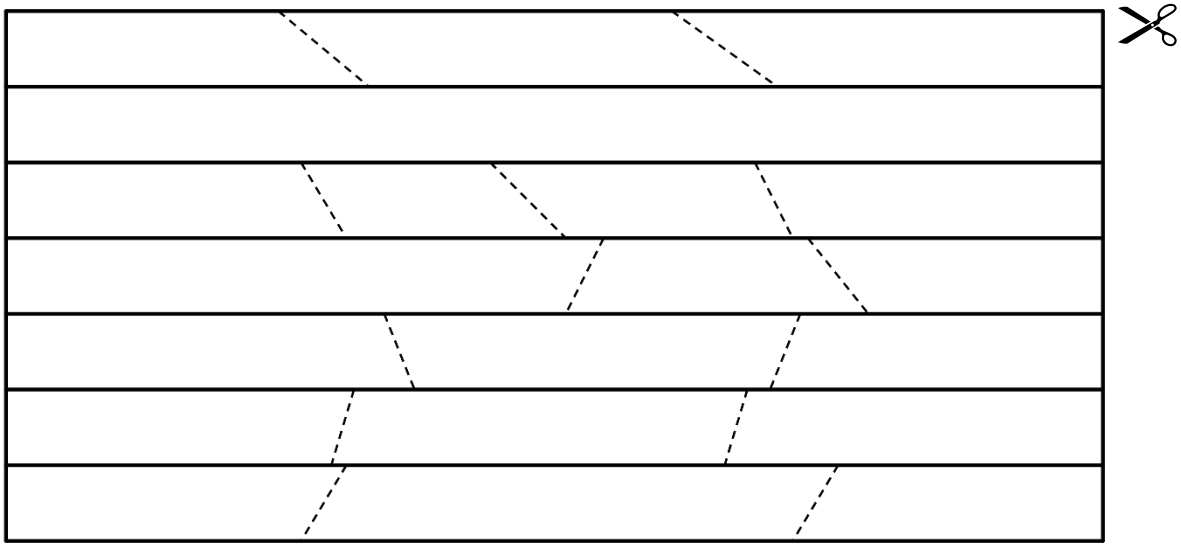

*Podle Pelánka: Hlavolamikon, str. 142*

**Šifra 14**

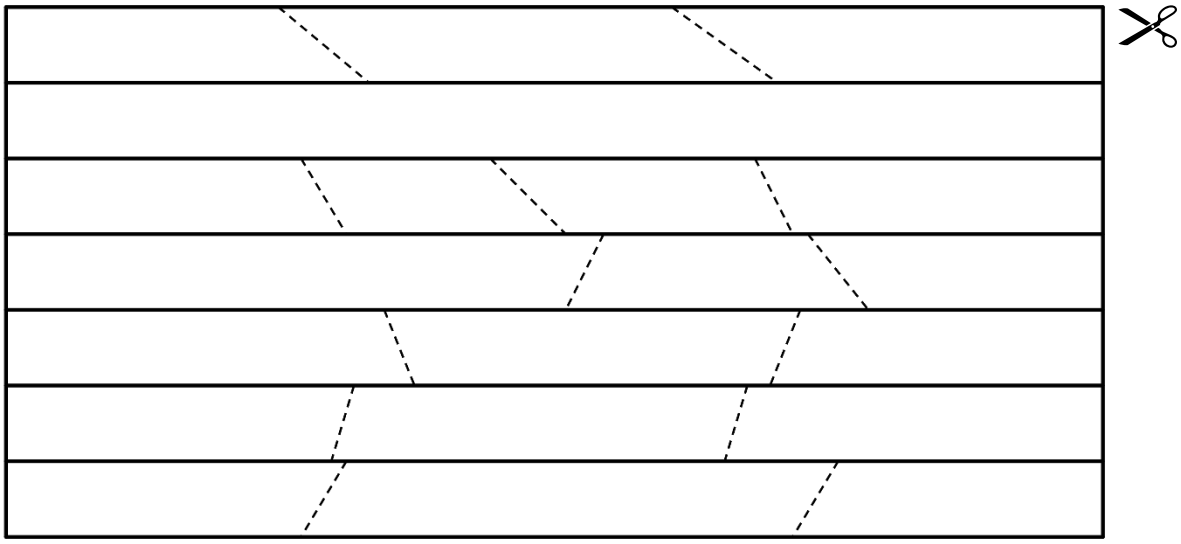

*Podle Pelánka: Hlavolamikon, str. 142*

**Šifra 15**

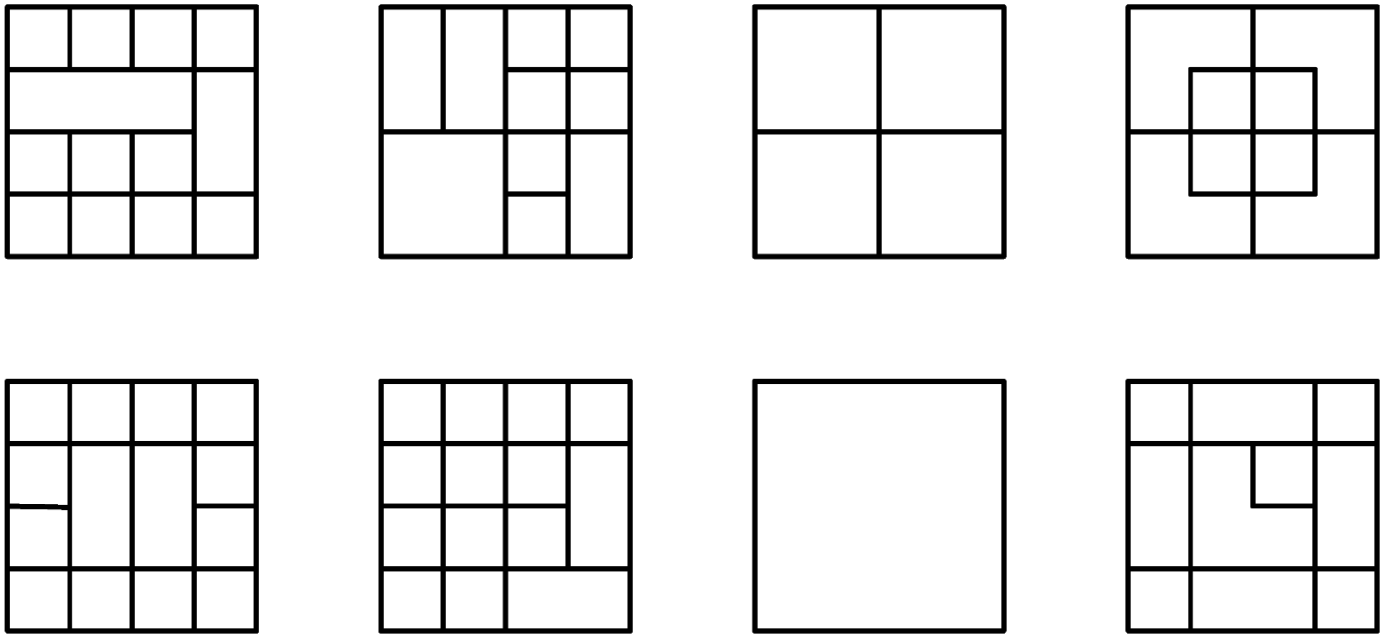

**Šifra 15**

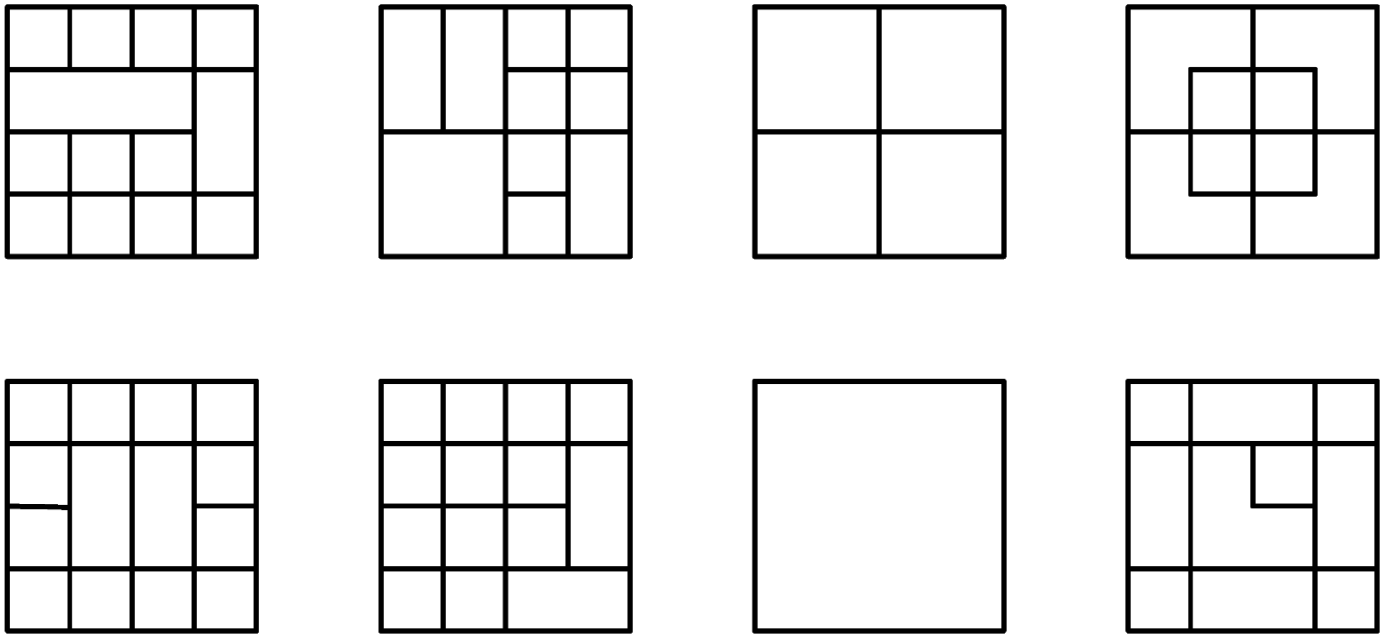